Worksheet 1

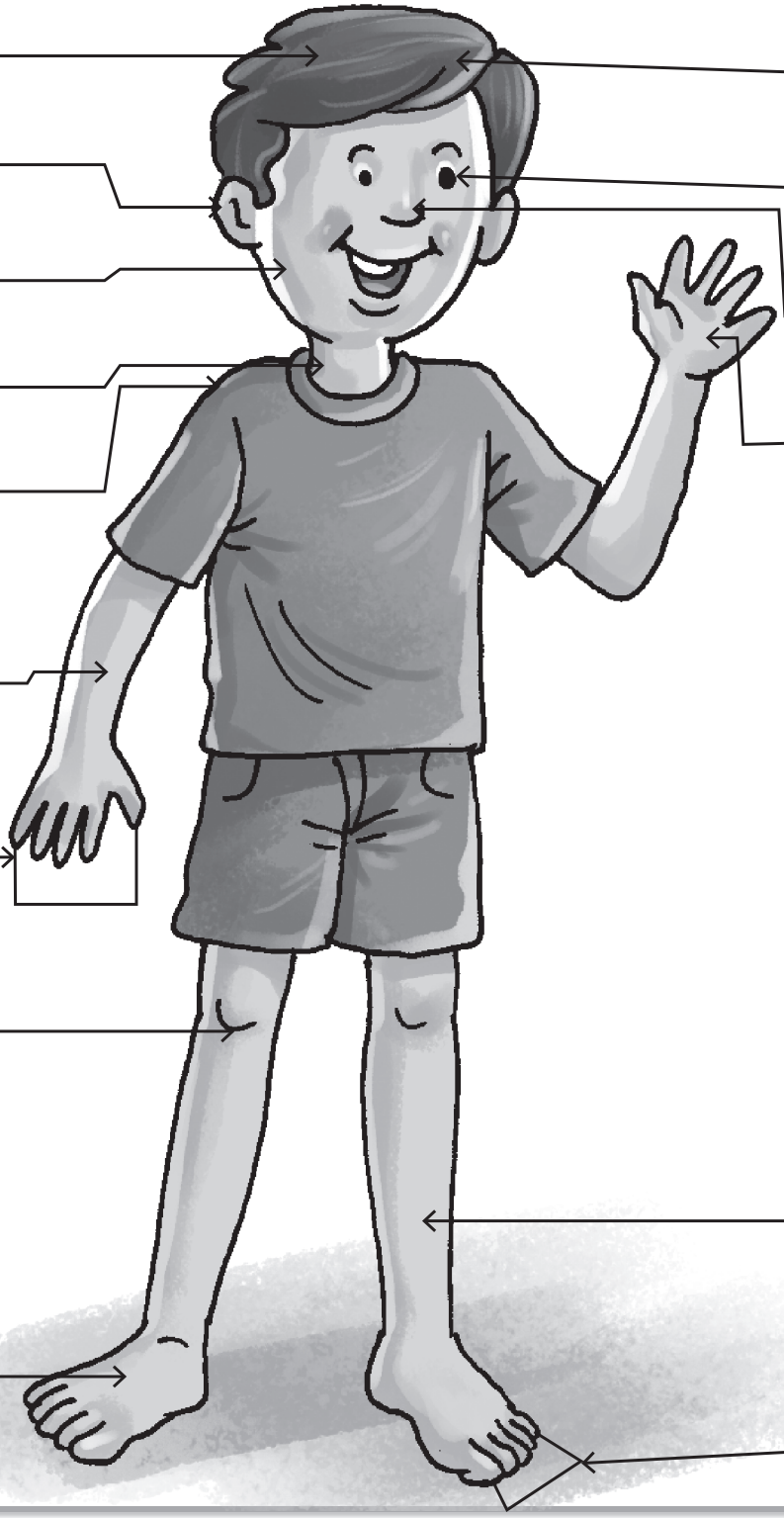

Name the body parts by unjumbling the names.

ahri

rae

keech

enkc

shluodre

amr

gfnrise

neke

otfo

dhae

yee

nsoe

ndah

egl

stoe

Worksheet 2

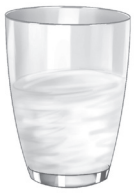

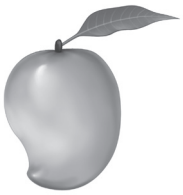

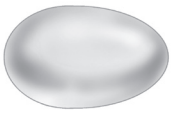

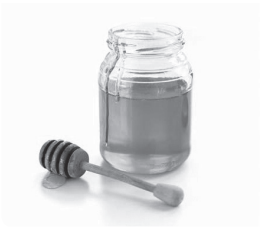

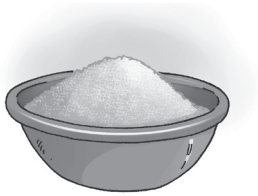

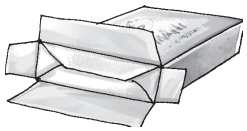

A. Write 'A' below the things we get from animals and 'P' below the things we get from plants.

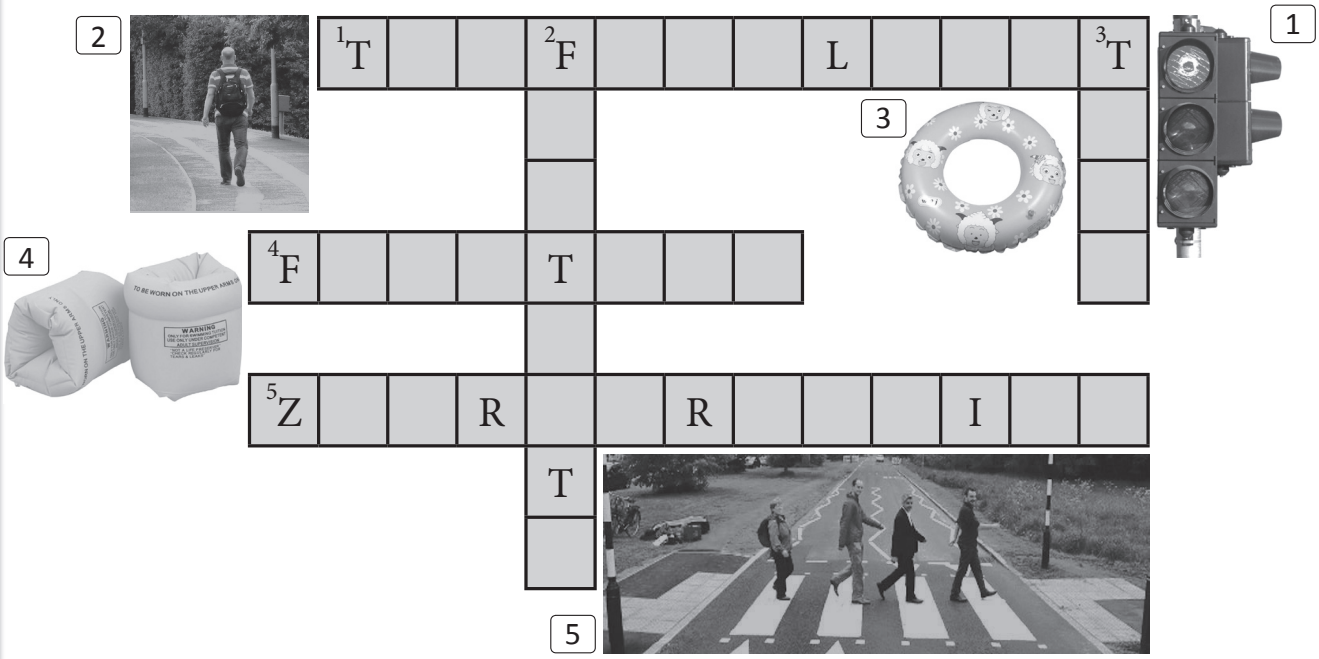

B. In the given puzzle, fill in the letters to complete the names of things that are related to our safety.

Worksheet 3

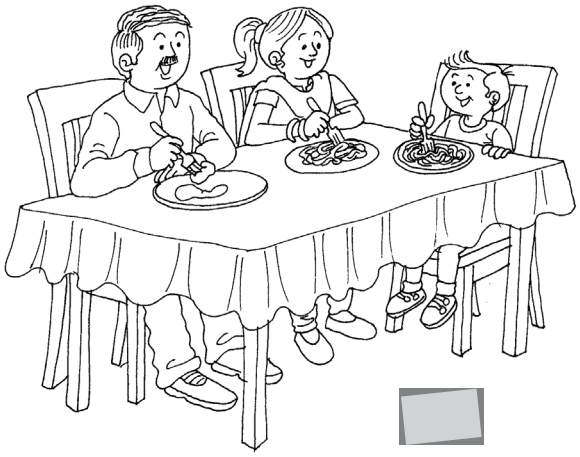

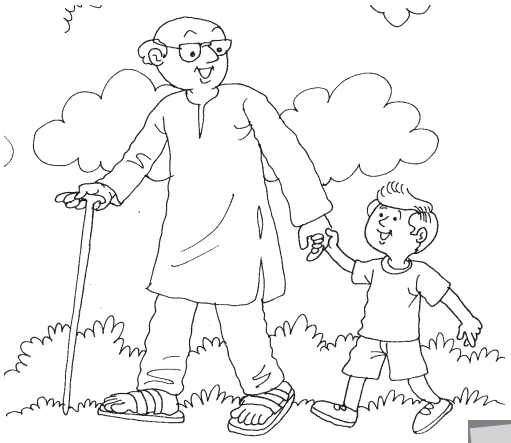

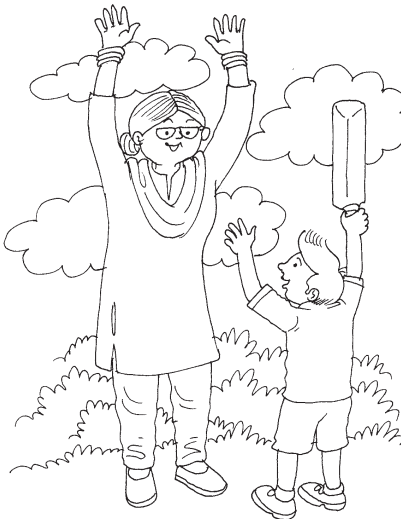

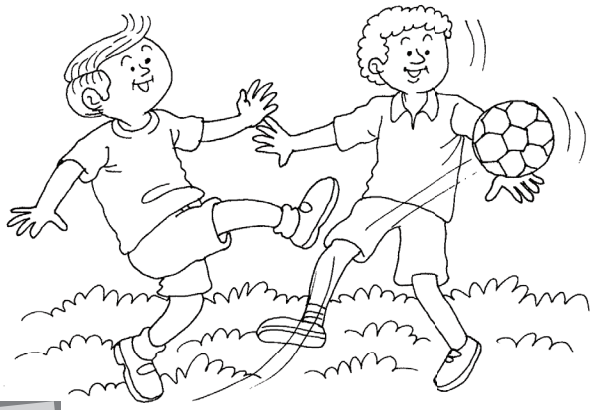

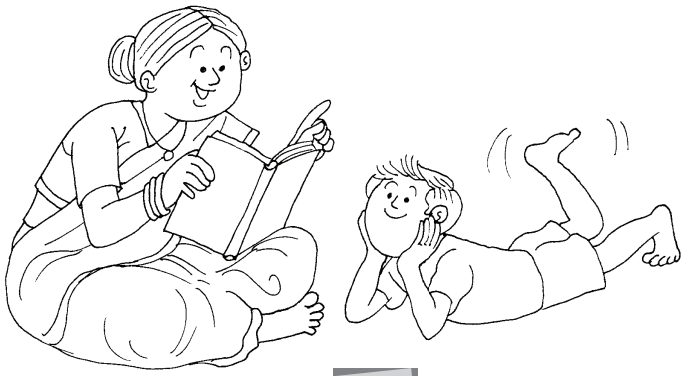

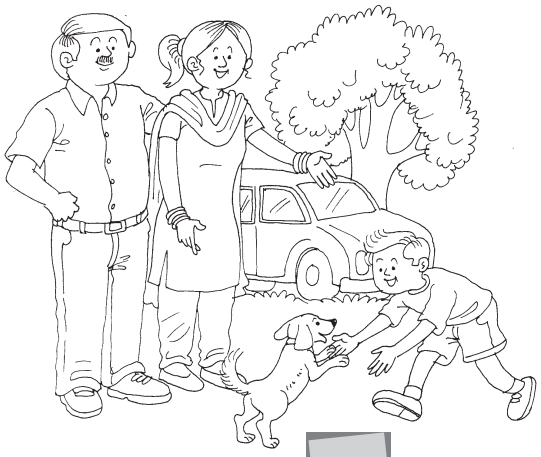

Colour the happy hours you have with your family.

Worksheet 4

They Help Us

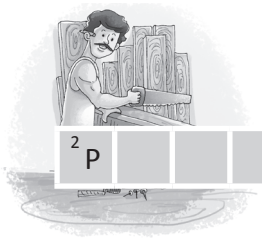

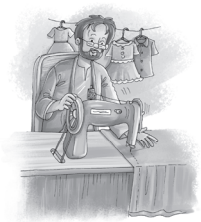

A. The following people help us in many ways. Look at the pictures of the people and complete the words grid with their names.

	1 C			P			3 T				
2 P				B							
										5 M	
						4 P	O			A	
				R							
										N	

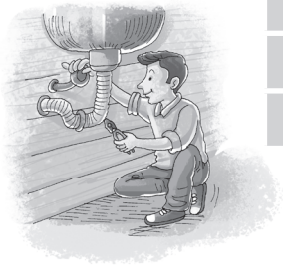

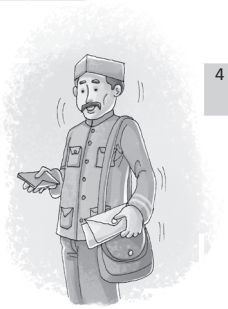

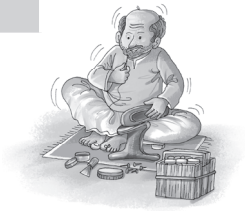

B. Find out the number of wheels each means of transport has. Write it in the box.

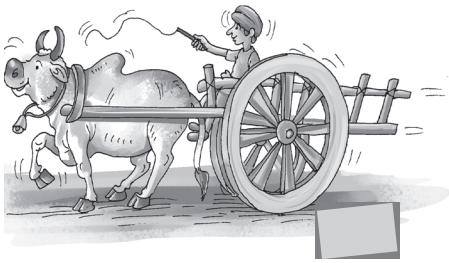

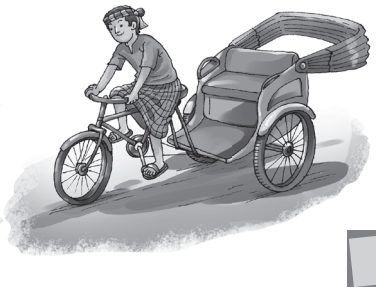

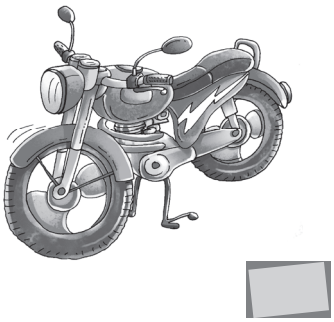

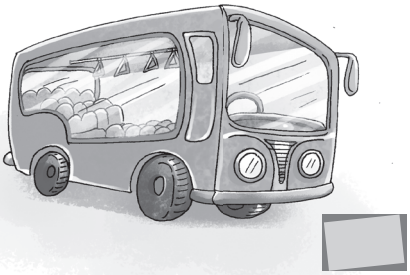

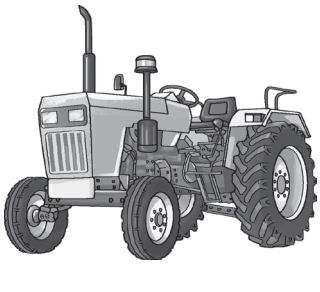

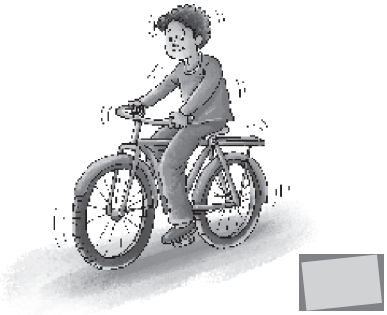

Worksheet 5

Save the Earth

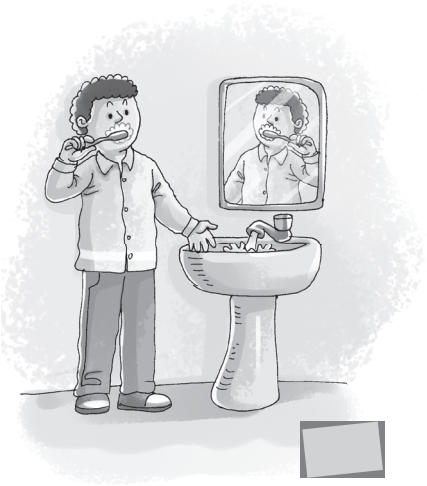

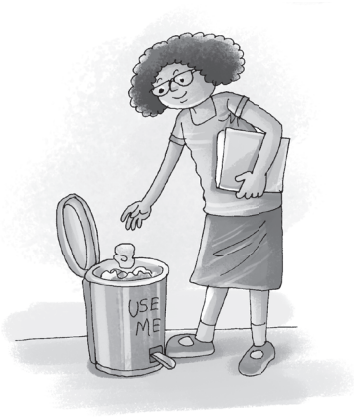

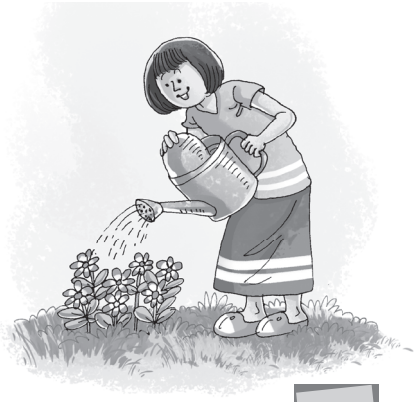

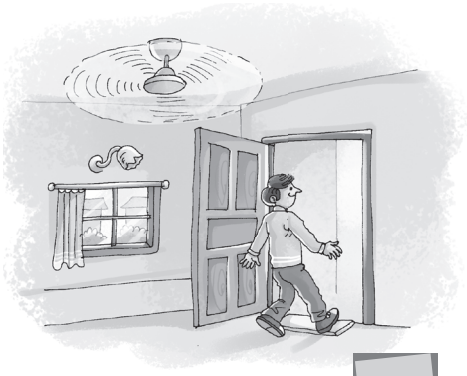

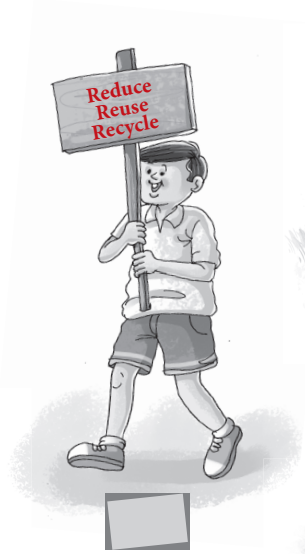

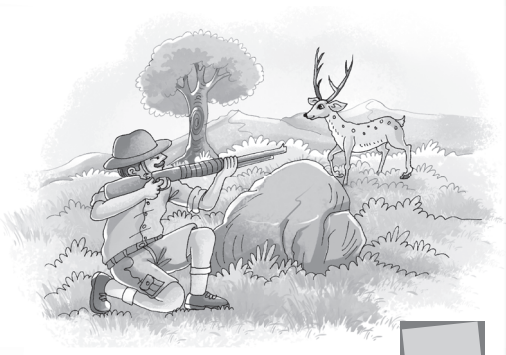

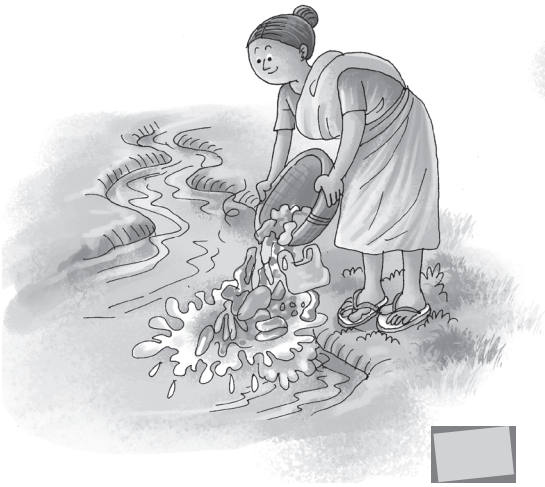

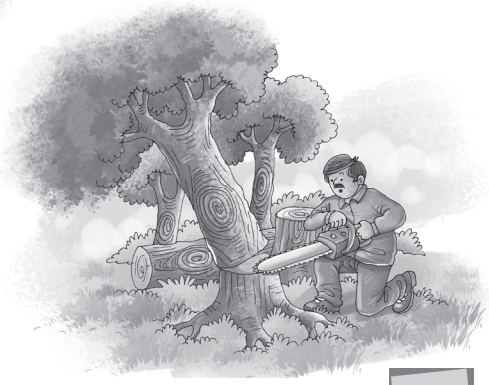

Tick (✓) the activities that are good for the Earth and cross (✗) the activities that 'are not good for' the Earth.