SUGGESTED CLASS ACTIVITIES

A. Colour the mouse button that:

1.

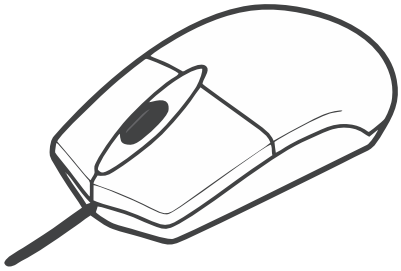

You commonly use to click the mouse.

2. You will use to double-click the mouse.

(a) 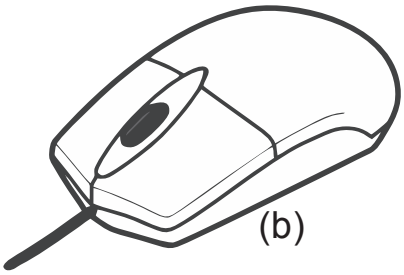 (b)

B. Circle the correct answer:

1. Which picture shows a double-click?

(a) 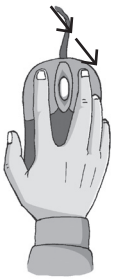

(b) 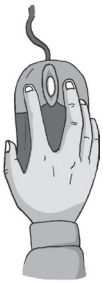

2. Which of these is a computer part?

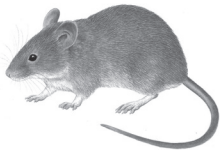

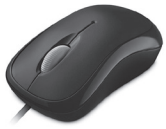

3. Which picture shows a right-click?

(a)

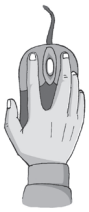

(b)

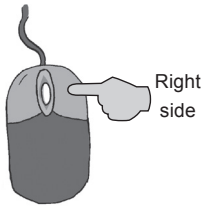

C. Find the words given in the box, in the grid and circle them.

pointer	moves	fast	drag	tail	small
three	buttons	draw	play	games	select

A	T	D	G	E	O	Q	B	U	P	T	P	Q	C	B
T	H	R	E	E	B	U	T	T	O	N	S	R	K	N
J	N	A	V	B	O	Y	A	E	I	Q	F	P	W	V
J	Y	W	E	P	L	K	I	R	N	E	K	L	B	A
S	Q	W	S	M	A	L	L	P	T	Q	R	P	W	V
P	E	P	L	A	Y	G	A	M	E	S	A	G	R	R
V	G	C	Z	V	I	N	K	D	R	A	G	A	T	S
Q	R	P	E	E	K	S	E	L	E	C	T	K	N	V
V	S	M	O	V	E	S	F	A	S	T	N	Q	C	B
J	Y	W	E	P	L	K	I	R	N	E	K	L	B	A
A	T	D	G	E	O	Q	B	U	P	T	P	Q	C	B
V	G	C	Z	V	I	N	K	D	R	A	G	A	T	S

D. Label the diagram and colour the picture.

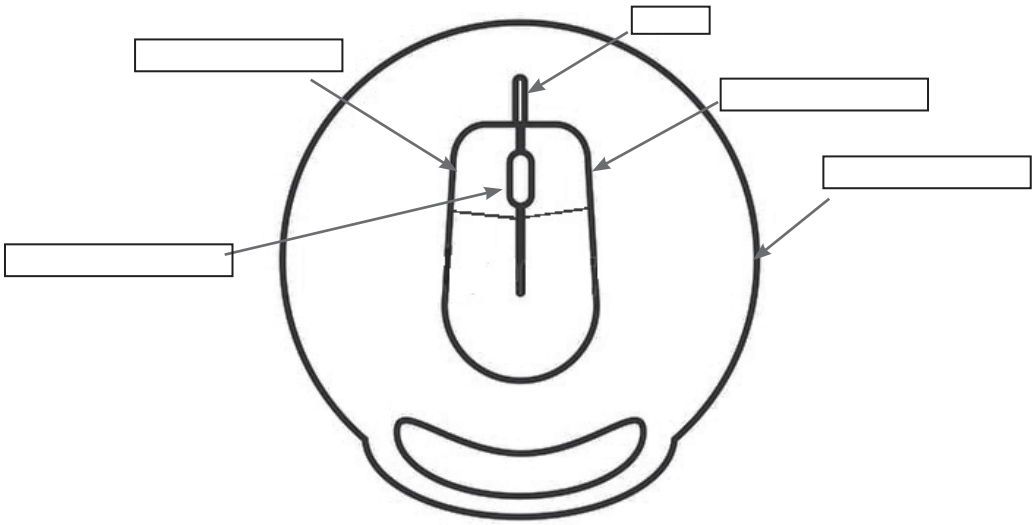

Right Button	Left Button	Wire
Mouse Pad	Scroll Wheel	